Name: _____

Revolutionary War

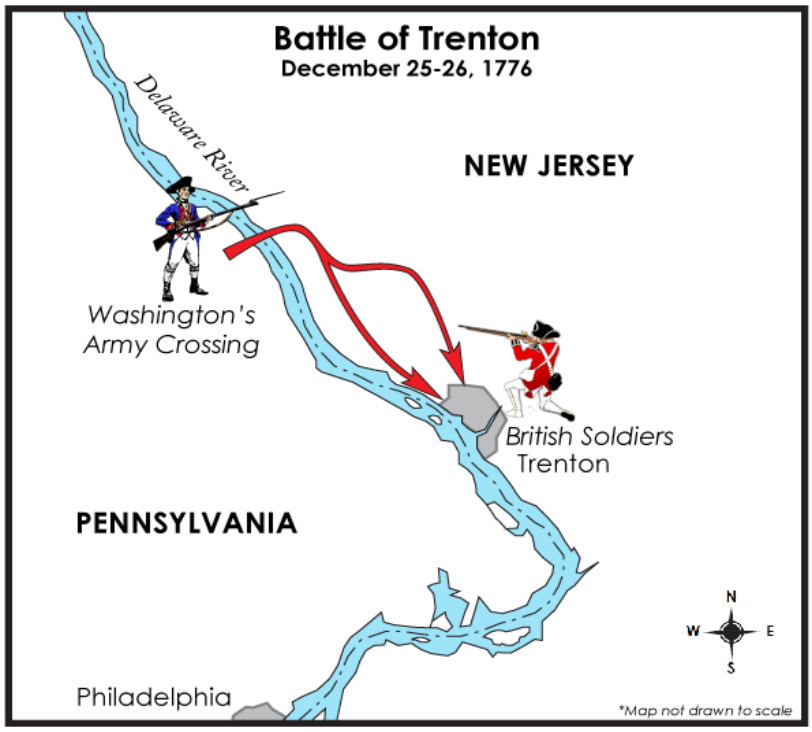

Use the map to answer the questions.

1. Philadelphia is ____ of Trenton.

- **a.** northeast
- **b.** northwest
- **c.** southeast
- **d.** southwest

2. After crossing the river, in which direction does Washington's army travel?

- **a.** northeast
- **b.** northwest
- **c.** southeast
- **d.** southwest

3.

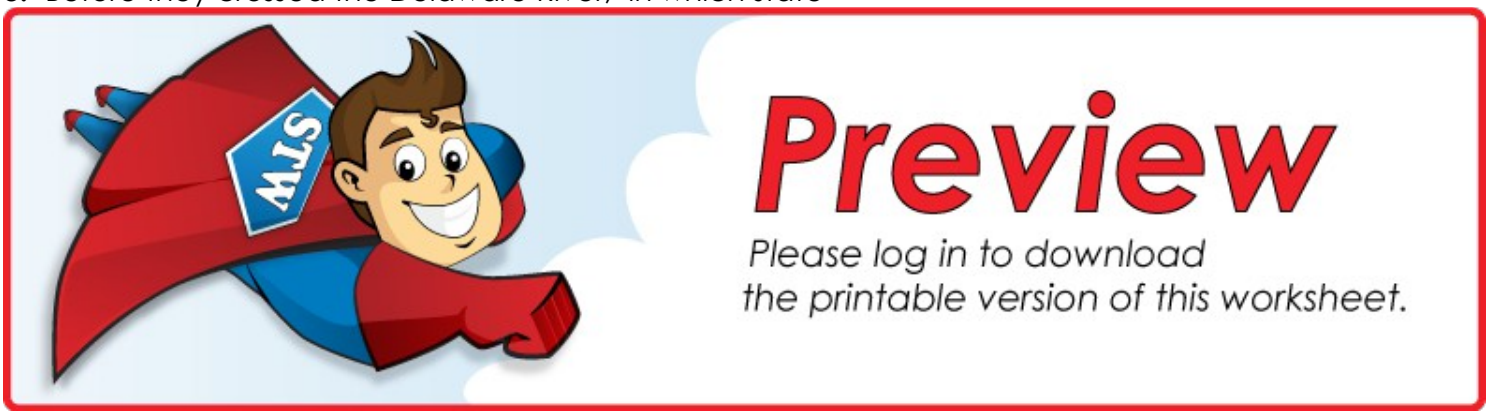

Before they crossed the Delaware River, in which state

- **a.** Washington's army traveled through Pennsylvania.
- **b.** The British army crossed the Delaware River.
- **c.** Washington's army split up into two groups.
- **d.** Washington's men walked for over a week.

7. When did the Battle of Trenton take place?

- **a.** after the signing of the Declaration of Independence
- **b.** before the signing of the Declaration of Independence
- **c.** after Washington became the first president of the United States
- **d.** after the British surrendered

ANSWER KEY

Revolutionary War

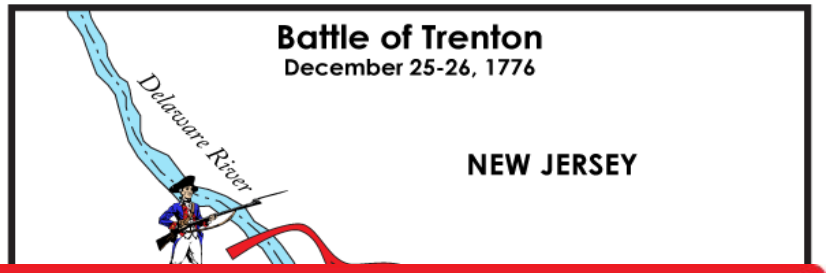

Use the map to answer the questions.

1. Philadelphia is ____ of Trenton.

a. northeast

b. northwest

Preview
Please log in to download
the printable version of this worksheet.

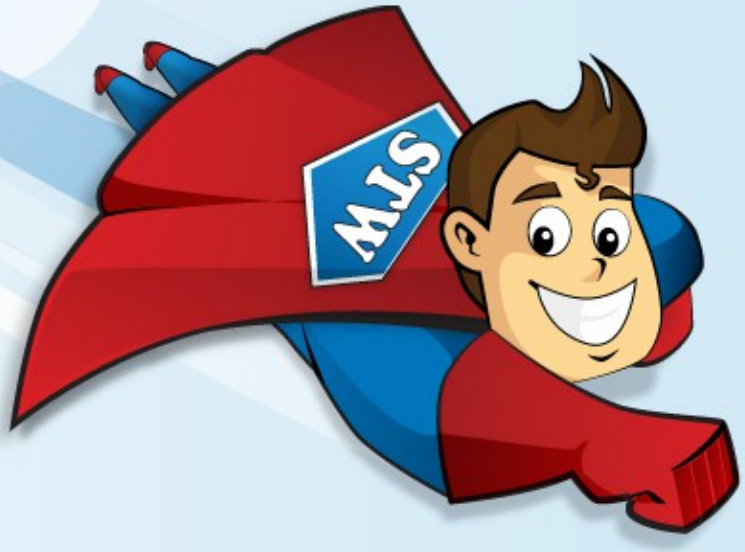

a. after the signing of the Declaration of Independence

b. before the signing of the Declaration of Independence

c. after Washington became the first president of the United States

d. after the British surrendered